H.W
6.7.21

Exercise

1. Count the following in tens and ones.

(a)

Tens	Ones
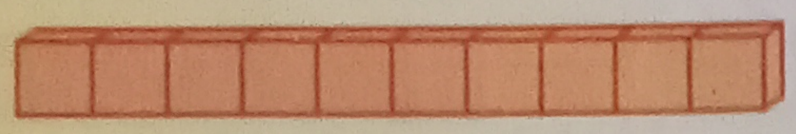	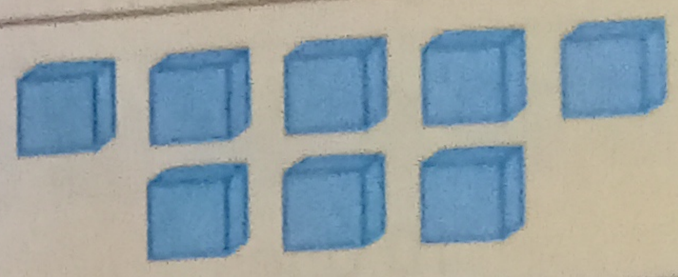

1 Tens + 8 Ones = 1 8

(b)

Tens	Ones
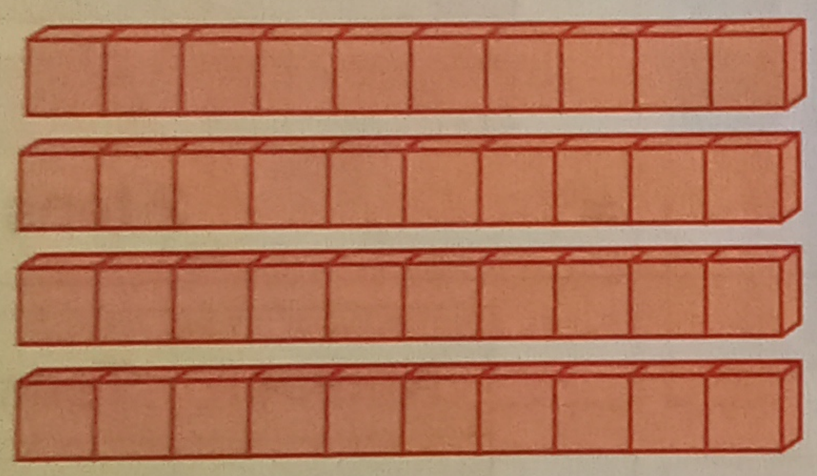	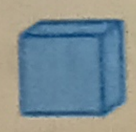

4 Tens + 1 One = 4 1

(c)

Tens	Ones
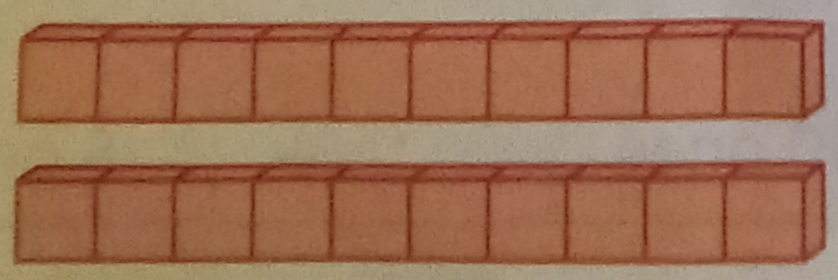	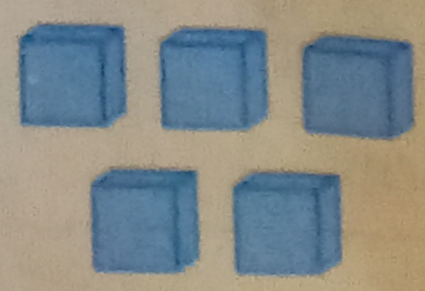

2 Tens + 5 Ones = 2 5

C.W
2.2.21

Count the following in tens

Tens

1. 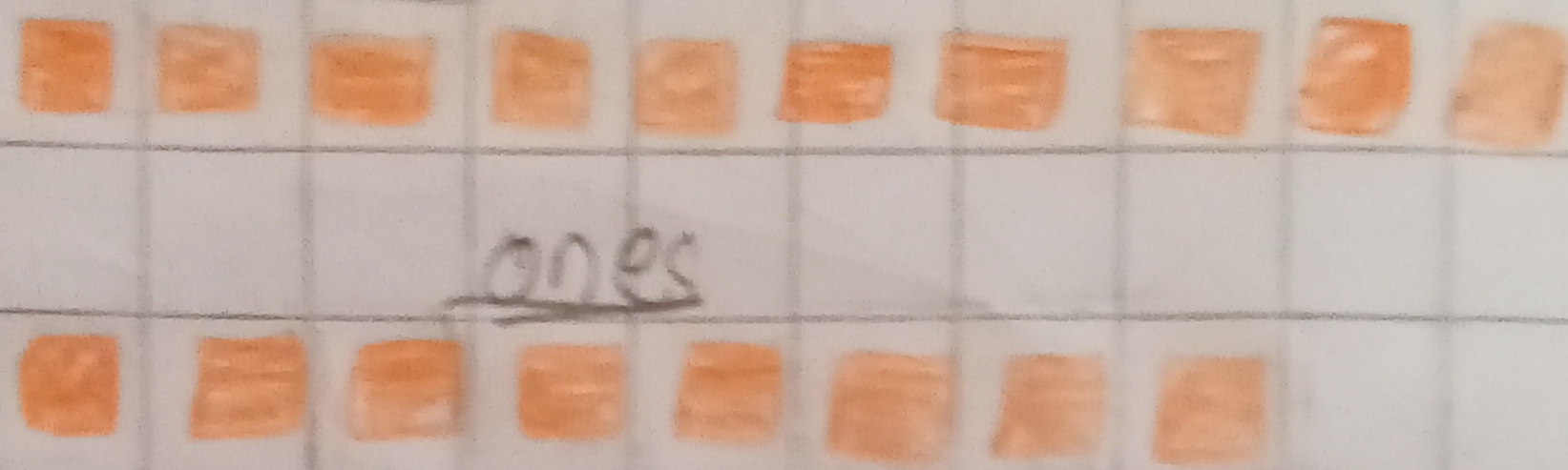

ones

$\boxed{1}$ tens + $\boxed{8}$ ones = $\boxed{1}$ $\boxed{8}$

Tens

6. 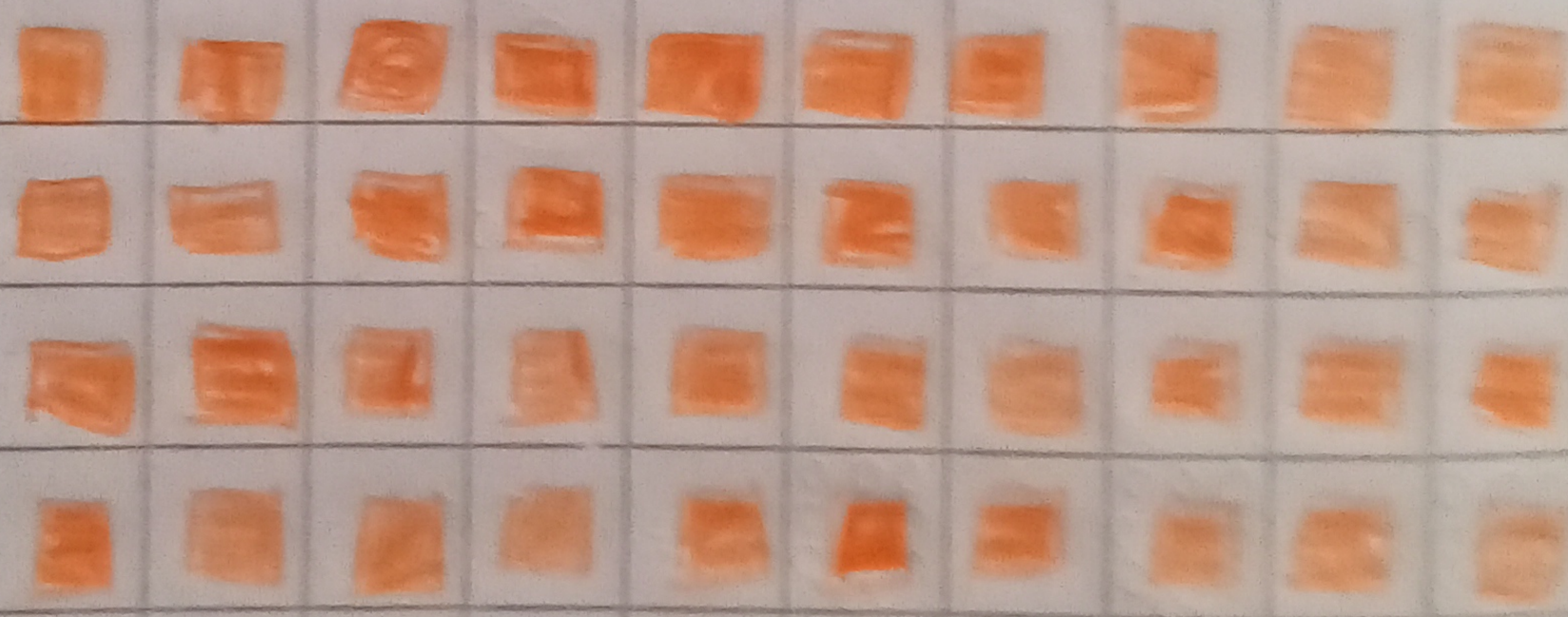

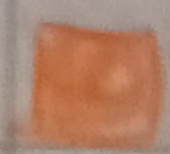

ones

$\boxed{4}$ tens + $\boxed{1}$ one = $\boxed{4}$ $\boxed{1}$

Tens

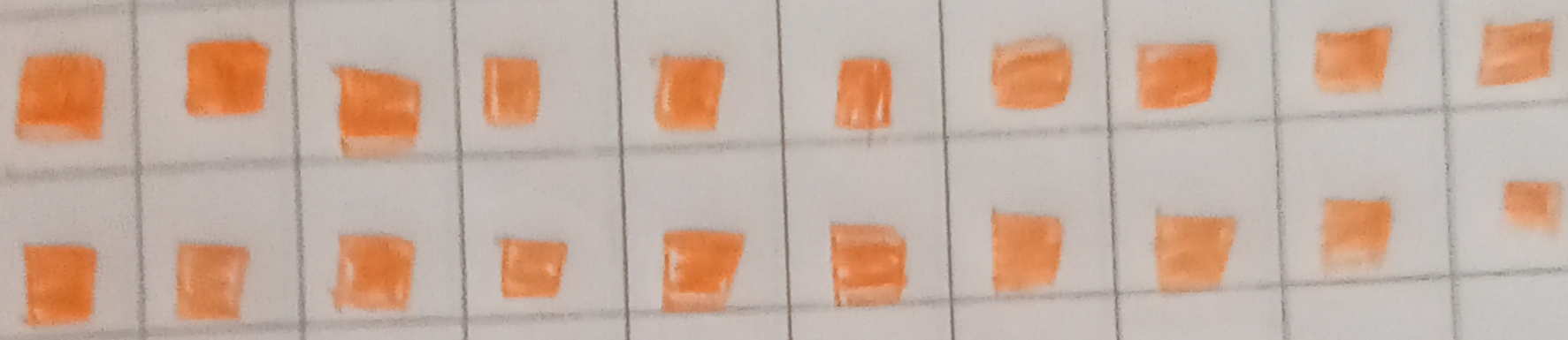

ones

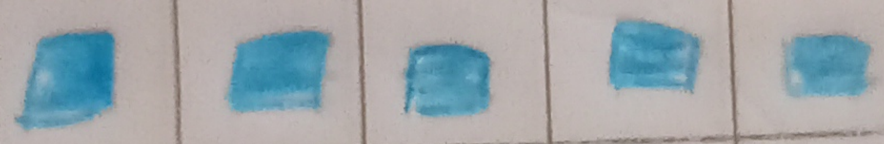

$\boxed{2}$ Tens + $\boxed{5}$ ones = $\boxed{2}\boxed{5}$