a)

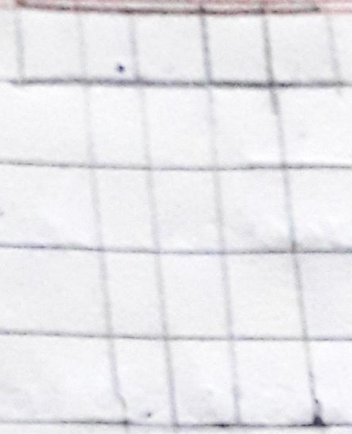

Area - 17 cm^2

b)

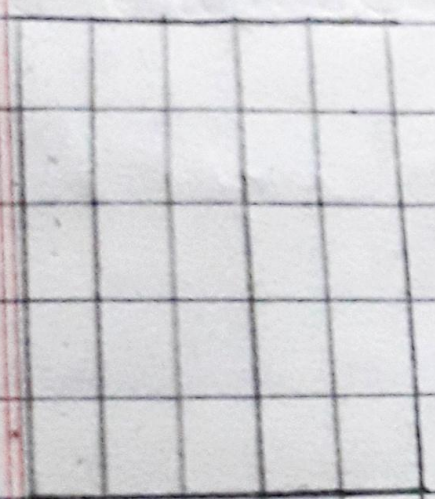

Area - 25 cm^2

c)

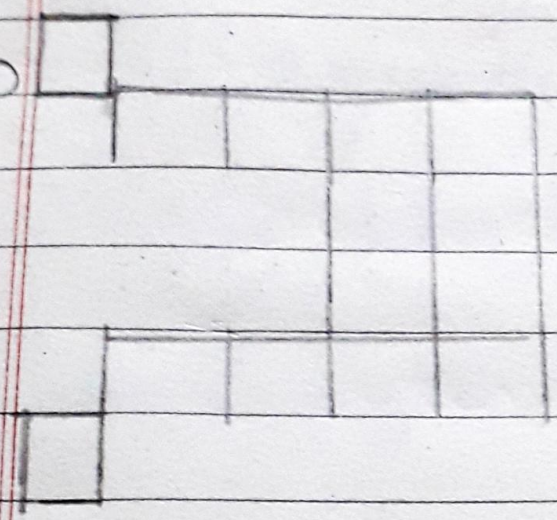

Area - 12 cm^2

d)

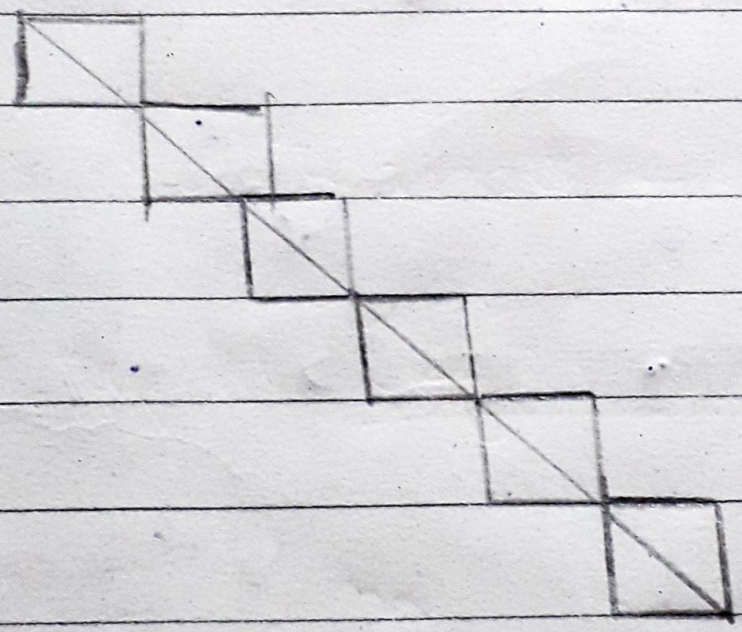

Area - 6 m^2

2:

a) 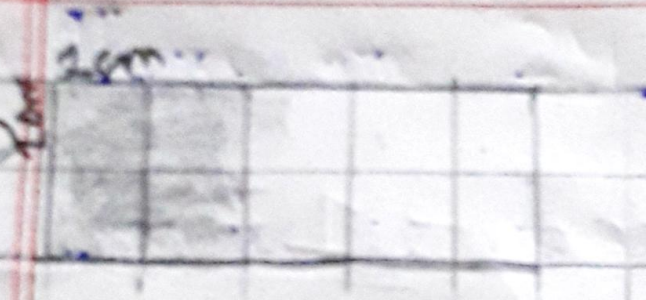

4 cm²

b) 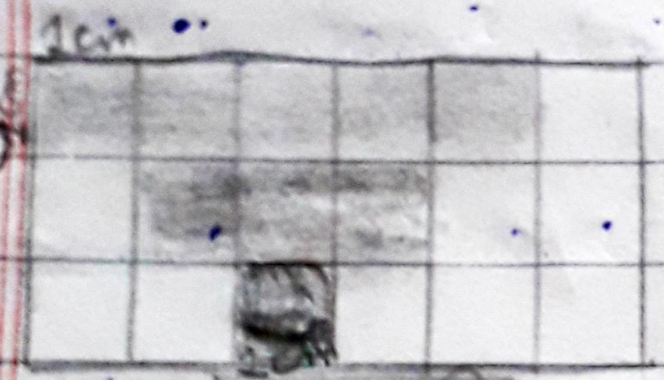

9 cm²

c) 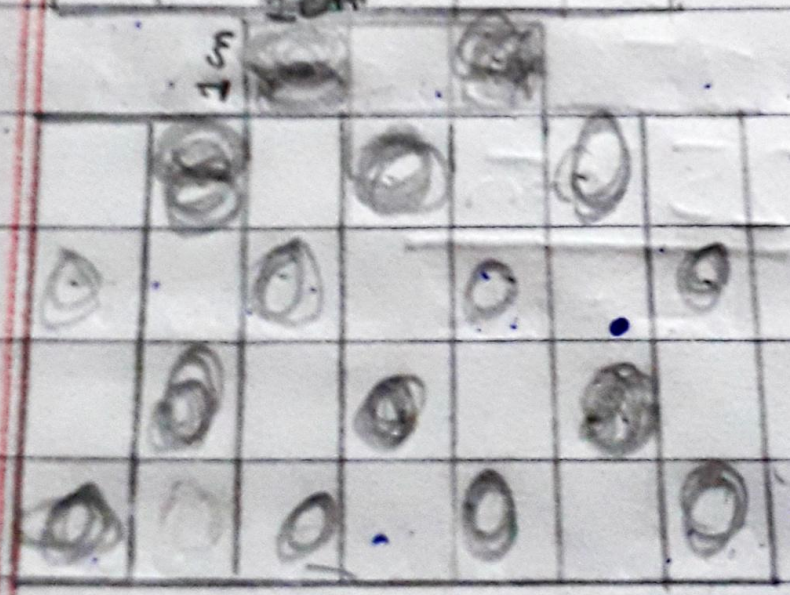

16 cm²

d) 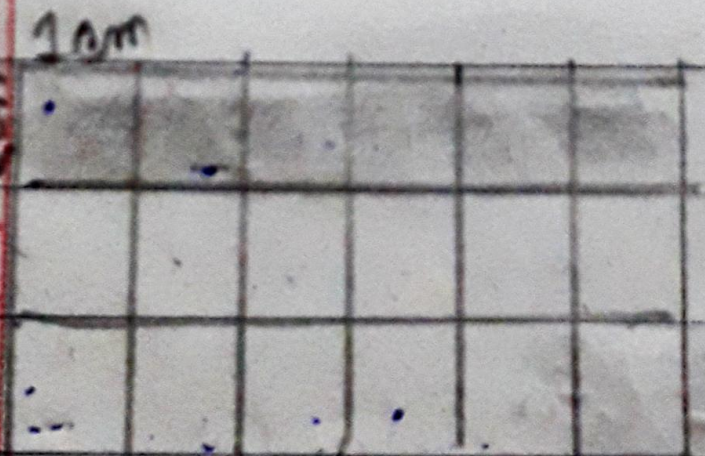

6 cm²