18/8/21

Date
Page

1. The Equator passes through a country. ~~have~~ ~~a~~. What kind of climate do you expect it to have?

Ans: I think the Equator passes through a country have a hot and wet throughout the year.

2.

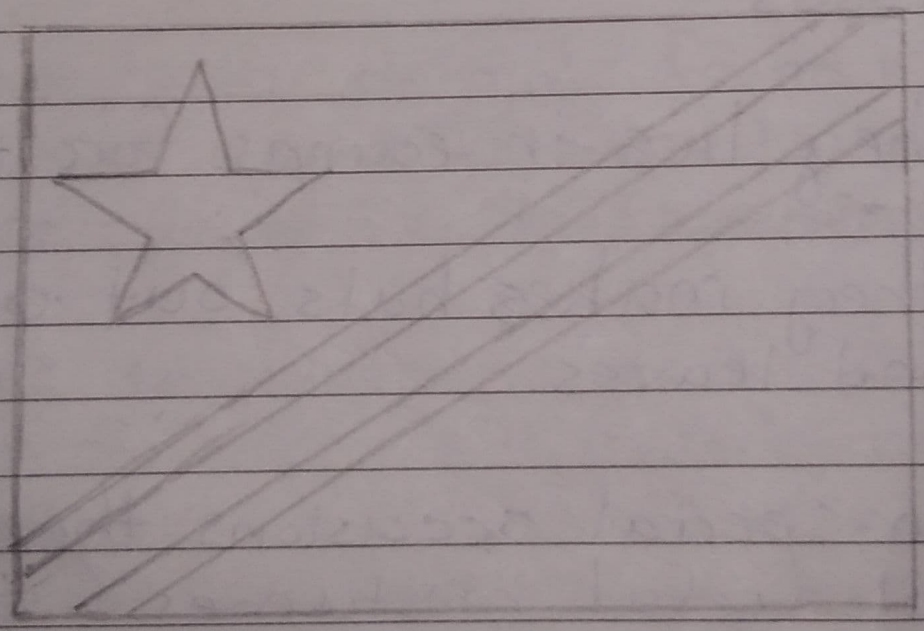

Draw the flag of DRC in the notebook.

Date
Page

3. Name the threee species of great apes lives in the DRC.

Ans: The three species of great apes lives in the DRC are ~~baboons~~ chimpanzee bonobo and gorillas.

4.

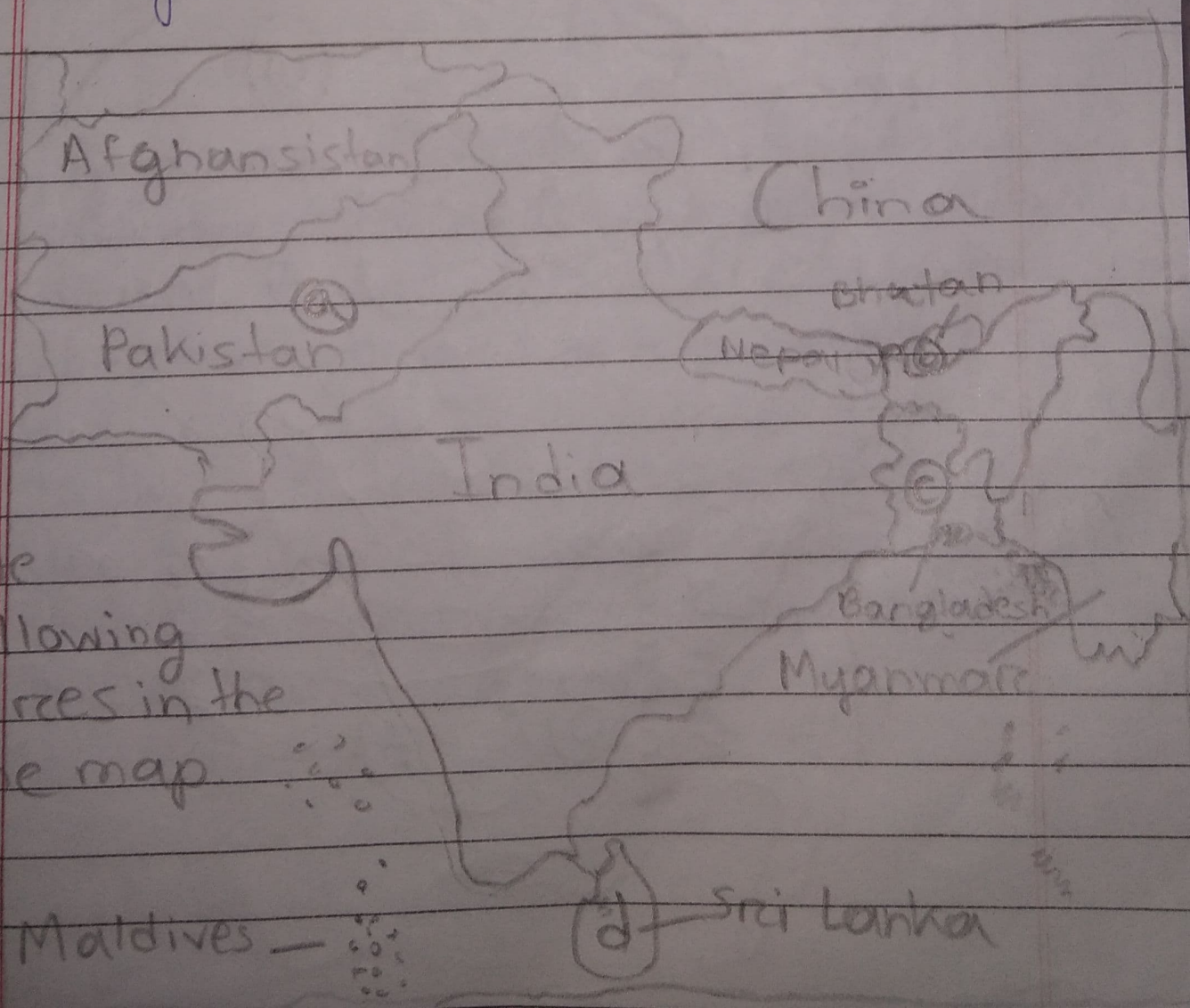

Draw or paste the India map with it neighbouring countries and the map of seven continents in your notebook.

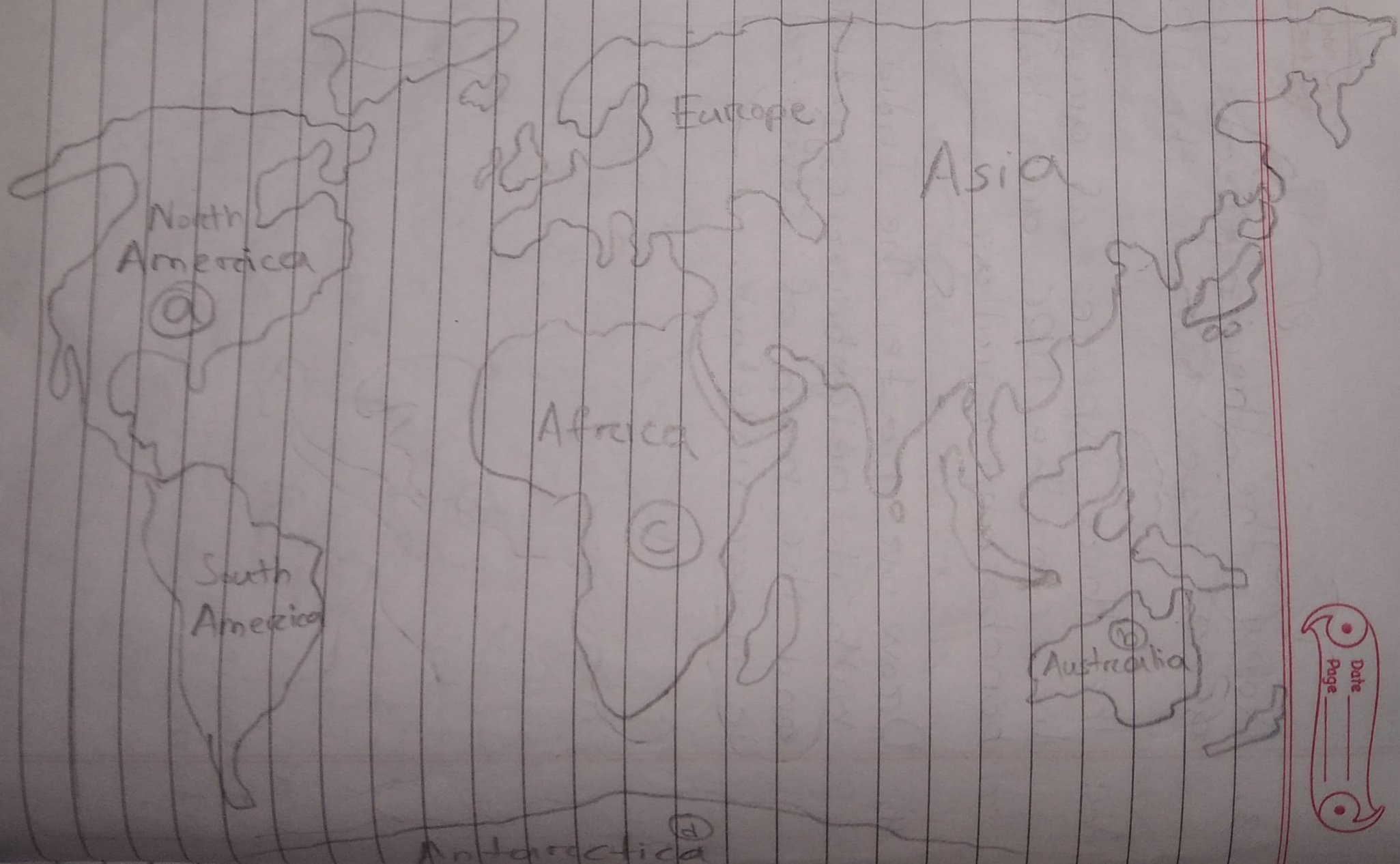

Indicate the following features in the Outline map

Maldives

Europe
Asia
North America
a
Africa
c
South America
b
Australia
d
Antarctica