6/7/21

H.W.

Exercise

1. Count the following in tens and ones.

(a)

Tens	Ones

1 Tens + 8 Ones = 1 8

(b)

Tens	Ones

4 Tens + 1 One = 4 1

(c)

Tens	Ones

2 Tens + 5 Ones = 2 5