	T	O
	(1)	
	1	3
	2	4
+	3	5
	7	2

Step 1 Add the ones together

3 ones + 4 ones + 5 ones = 12 ones

12 ones = 10 ones + 2 ones

= 1 ten + 2 ones

Write 2 under ones' column and carry over 1 ten to the tens' column.

Step 2 Add the tens together including the carry over

1 ten + 2 tens + 3 tens + 1 ten (carry over)

= 7 tens

Write 7 under tens' column. Ans 72

Exercise

Add the following by regrouping.

	T	O
	(1)	
	8	6
+	1	5
	1	01

	T	O
	1	
	4	7
+	4	5
	9	2

	T	O
	(1)	
	3	5
+	4	6
	[illegible]	[illegible]

	T	O
	(1)	
	7	5
+	1	5
	[illegible]	[illegible]

	T	O
	1	
	7	5
+	1	6
	[illegible]	[illegible]

	T	O
	(1)	
	5	7
+	1	3
	7	0

	T	O
	1	
	3	9
+	2	7
	6	6

	T	O
	(1)	
	5	8
+	1	8
	7	6

	T	O
	(1)	
	5	5
+	0	7
	6	2

	T	O
	1	
	1	9
+	1	7
	3	6

	T	O
	(1)	
	4	3
	1	4
+	2	3
	8	0

	T	O
	1	
	2	3
	3	5
+	3	6
	9	4

	T	O
	(1)	
	1	4
	4	5
+	2	7
	9	6

	T	O
	(1)	
	2	2
	5	5
+	1	4
	9	6

	T	O
	(1)	
	3	8
	1	4
+	2	2
	7	3

Example

Add 12 and 15

	T	O
	1	2
+	1	5
	2	7

Method

Step 1 : Write the tens digit below tens' column and the ones digit below ones' column

Step 2 : First, add the ones together and write below ones' column

2 ones + 5 ones = 7 ones

Step 3 : Then, add the tens together and write below tens' column

1 ten + 1 ten = 2 tens

Ans. 27

Exercise

Add the following

T	O
3	5
+ 1	2
4	7

T	O
1	3
+ 2	5
3	8

T	O
5	4
+ 3	2
8	6

T	O
4	2
+ 3	5
7	7

T	O
2	3
+ 2	0
4	3

T	O
4	4
+ 2	2
6	6

T	O
2	5
+ 3	3
5	8

T	O
5	5
+ 2	2
7	7

T	O
7	2
+ 2	0
9	2

T	O
6	0
+ 2	0
8	0

T	O
3	3
+ 1	1
4	4

T	O
7	9
+ 2	0
9	9

T	O
7	6
+ 1	1
8	7

T	O
9	5
+ 0	2
9	7

T	O
8	5
+ 1	0
9	5