Exercise

Add the following.

T	O
3	5
+ 1	2
4	7

T	O
1	3
+ 2	5
3	8

T	O
5	4
+ 3	2
8	6

T	O
4	2
+ 3	5
7	7

T	O
2	3
+ 2	0
4	3

T	O
4	4
+ 2	2
6	6

T	O
2	5
+ 3	3
5	8

T	O
5	5
+ 2	2
7	7

T	O
7	2
+ 2	0
9	2

T	O
6	0
+ 2	0
8	0

T	O
3	3
+ 1	1
4	4

T	O
7	9
+ 2	0
9	9

T	O
7	6
+ 1	1
8	7

T	O
9	5
+ 0	2
9	7

T	O
8	5
+ 1	0
9	5

Add the following by regrouping.

T	O
1	
8	6
+ 1	5
1	0 1

T	O
1	
4	7
+ 4	5
9	2

T	O
1	
3	5
+ 4	6
8	1

T	O
1	
7	5
+ 1	5
9	0

T	O
1	
7	5
+ 1	6
9	1

T	O
1	
5	7
+ 1	3
7	0

T	O
1	
3	9
+ 2	7
6	6

T	O
1	
5	8
+ 1	8
7	6

T	O
1	
5	5
+ 0	7
6	2

T	O
1	
1	9
+ 1	7
3	6

T	O
1	
4	3
1	4
+ 2	3
8	0

T	O
1	
2	3
3	5
+ 3	6
9	4

T	O
1	
1	4
4	5
+ 2	7
8	6

T	O
1	
2	2
5	5
+ 1	4
9	1

T	O
1	
3	8
1	4
+ 2	2
7	4