









Hw
7/12/21

Exercise - 15D

Date _____
Page _____

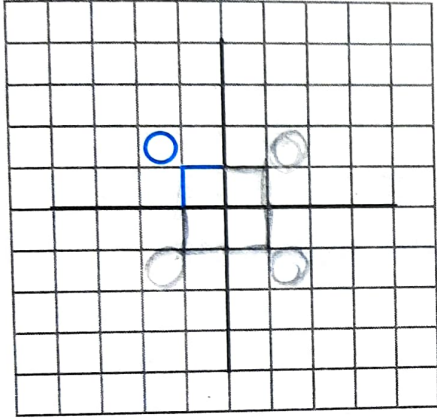
Date _____
Page _____

2. Draw the geometrical figure and write the number of lines of symmetry possible for each.

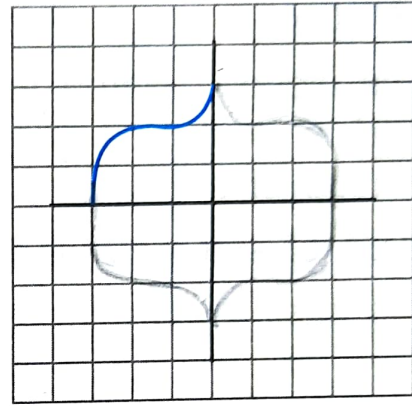


3 Complete the following figures using graph paper.

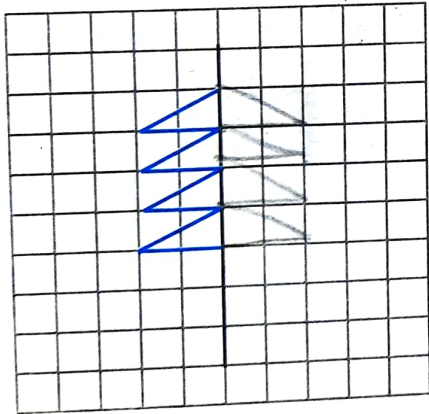
(a)



(b)



(c)



(d)

