Exercise

1. Count the following in tens and ones.

(a)

Tens	Ones
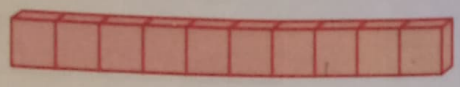	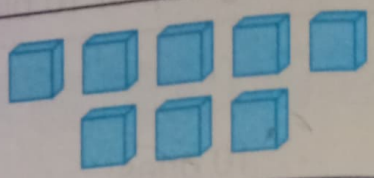

18 = [1] Tens + [8] Ones = [1] [8]

(b)

Tens	Ones
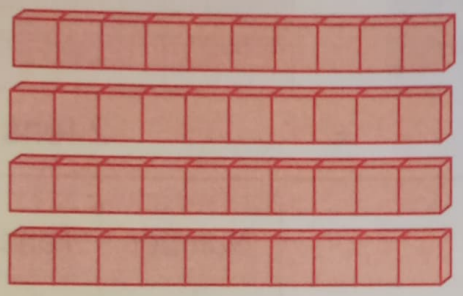	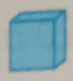

41 = [4] Tens + [1] One = [4] [1]

(c)

Tens	Ones
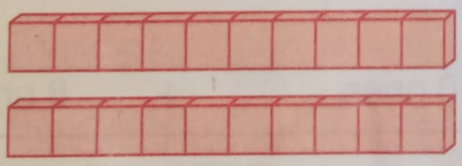	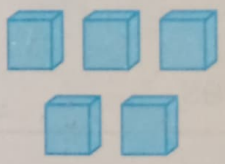

25 = [2] Tens + [5] Ones = [2] [5]