H.W
16/8/21

Q1> The Equator passes through a country. What kind of climate do you expect it to have?

Ans> If the Equator passes through a country, it will have a hot and wet climate throughout the year.

Q2> Draw the flag of DRC in the notebook.

Ans>

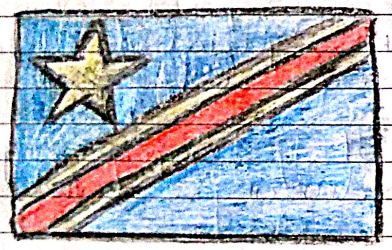

Q3> Name the three ~~great~~ species of great apes living in the DRC.

Ans> The three species of great apes living in the DRC are:

i> The Bonobo

ii> The gorilla

iii> The common chimpanzee.

Q4> Draw or paste the India map with its neighbouring countries and the map of seven continents in your notebook.

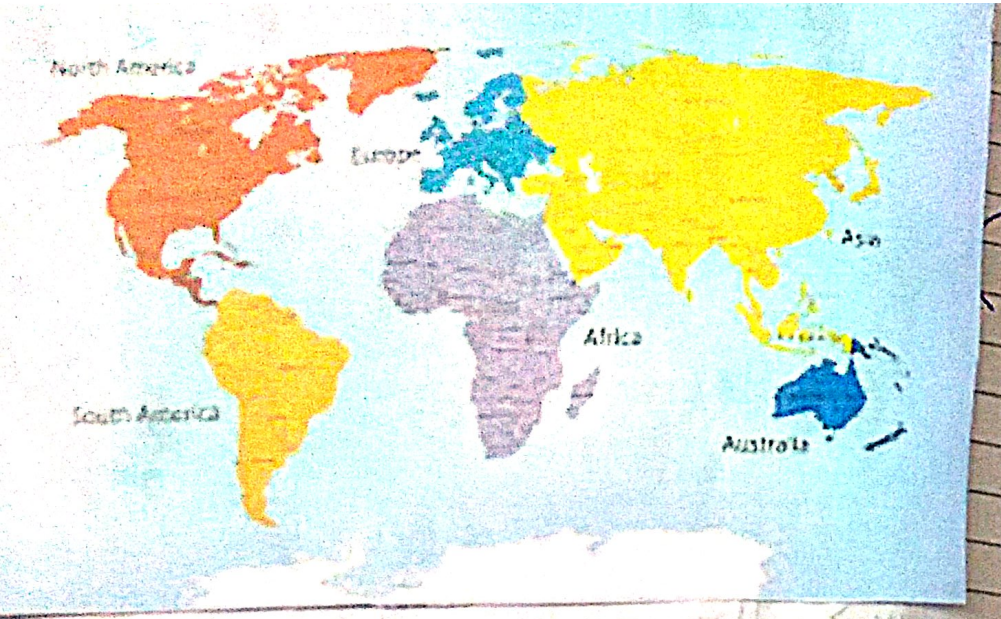

World Map (Continents)

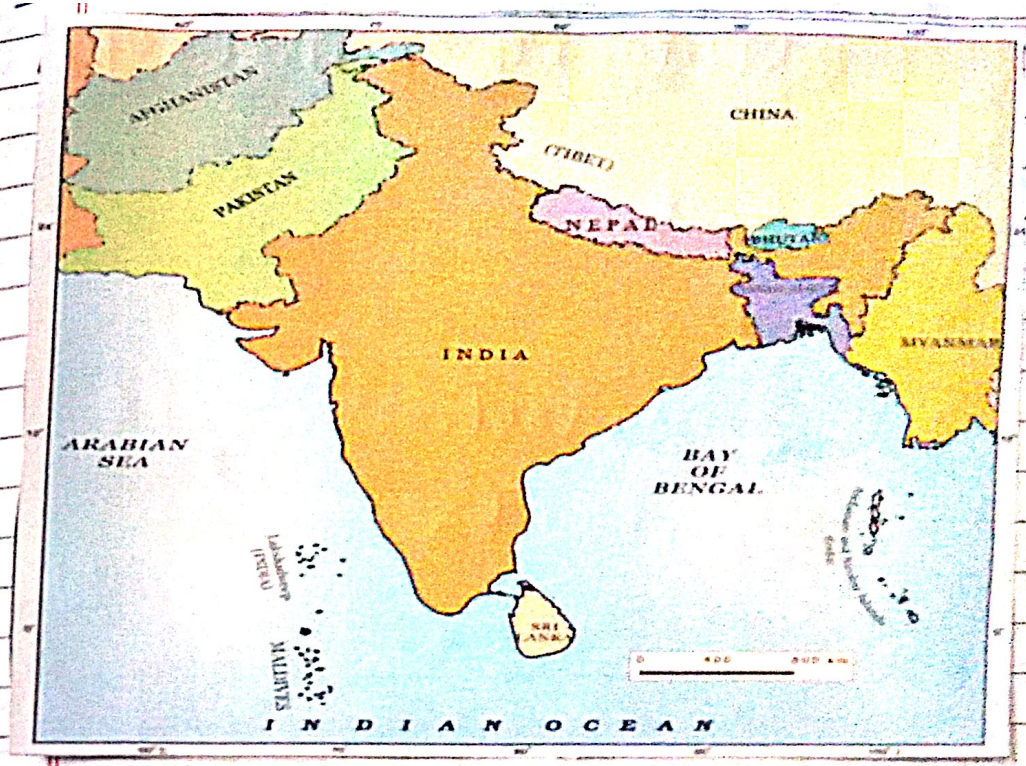

India's Neighbouring Countries