1. Tick (✓) the object which has more capacity in each group.

(a)

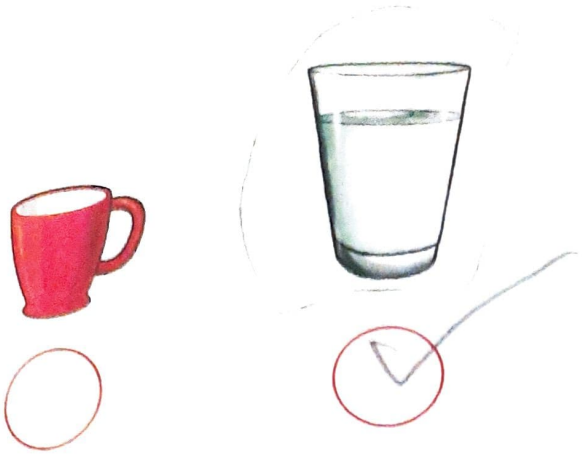

(b)

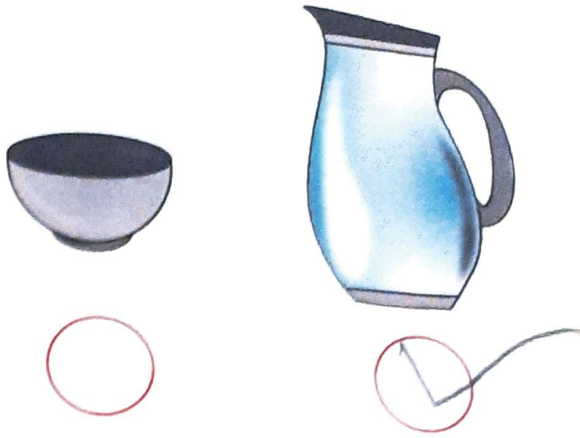

(c)

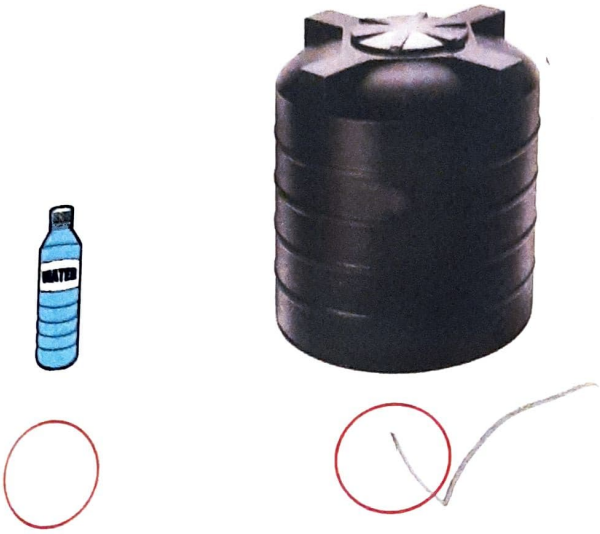

(d)

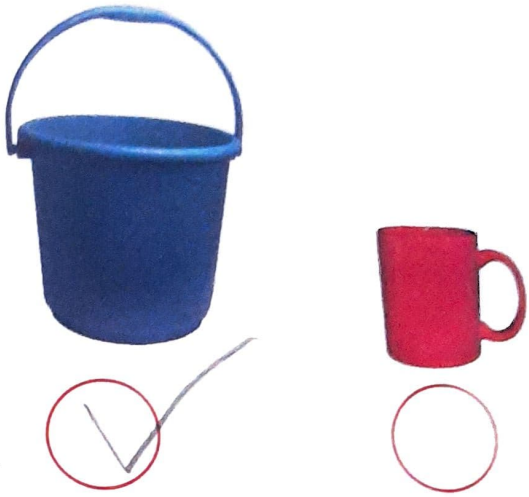

2.

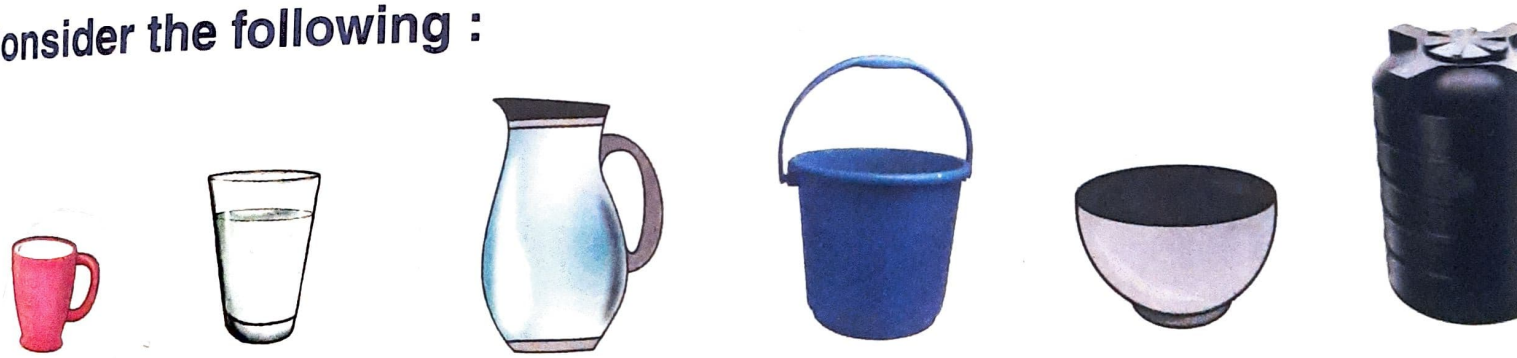

Consider the following :

1 2 3 4 5 6

(a) Arrange the above in the order of their increasing capacity, by pu
their numbers in boxes.

1	2	5	3	4	6

(b) Which vessel has the greatest capacity ? 6

(c) Which vessel has the least capacity ? 1